Surface Area of Cylinders

Instructions: Find the surface are of each cylinder below. Be sure to show all appropriate workings. (8SS3.4)

1.

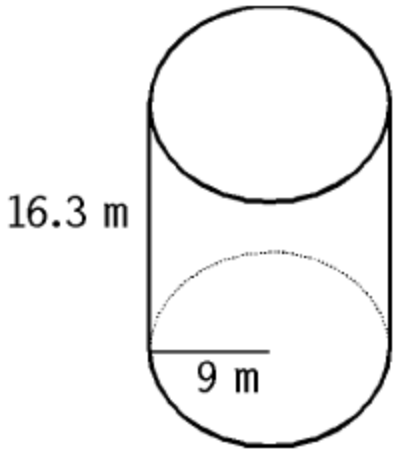

2.

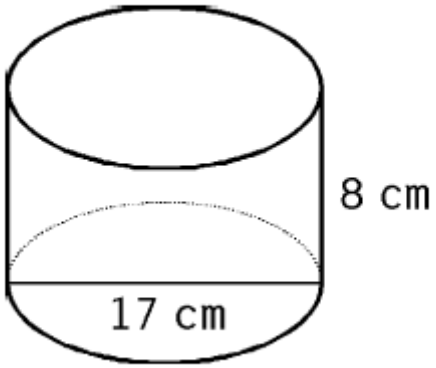

3.

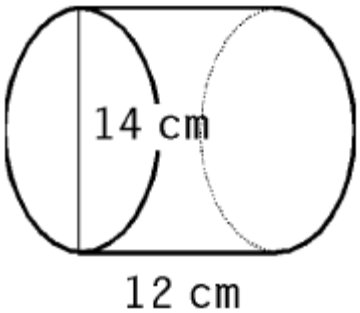

4.

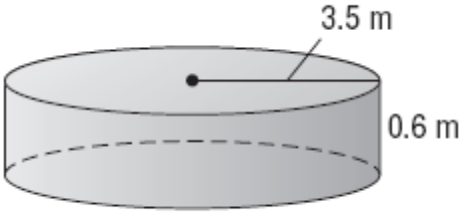

5.

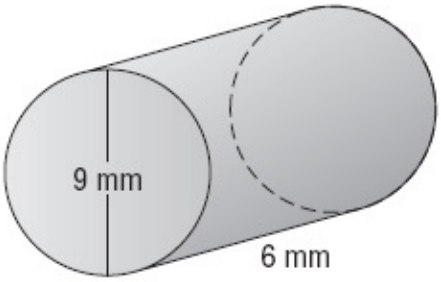

6.

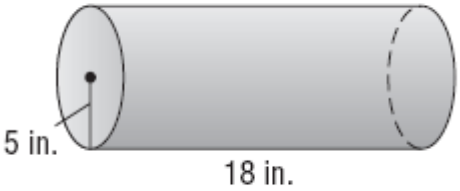