1) Match each sentence beginning in column A to an ending in column B.

A	B
1. To represent a percent greater than 100%, _____	**A. shade squares from the hundred grid to show the whole number and part of one square to show the fraction.**
2. To represent a fractional percent greater than 1%, _____	**B. shade part of a square on the hundred grid.**
3. To represent a whole percent, _____	**C. Shade more than one hundred grid.**
4. To represent a fractional percent between 0% and 1%, _____	**D. Shade full squares on a hundred grid.**

2) What percent does each diagram represent?

A)

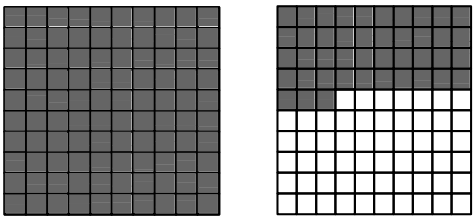

B)

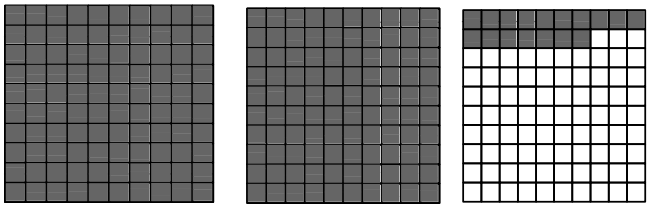

C)

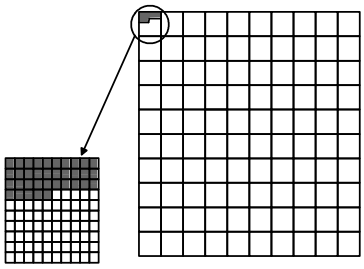

D)

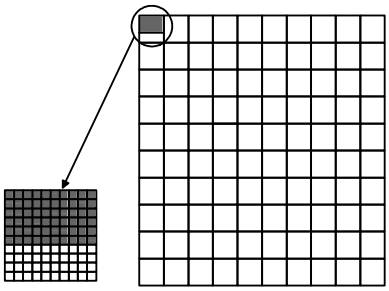

E)

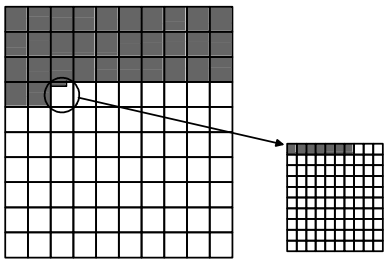

F)

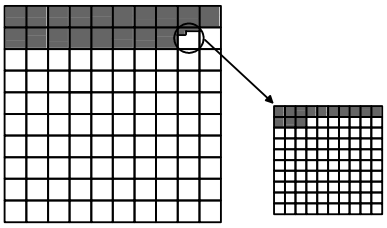

3) Represent each percents on the grids provided.

A) 140 %

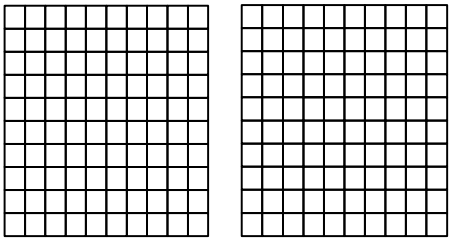

B) 123%

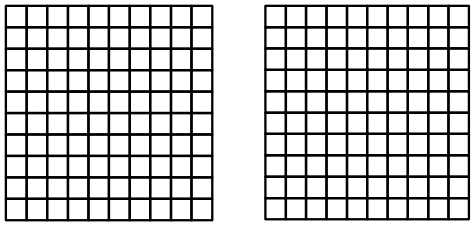

C) 46.58%

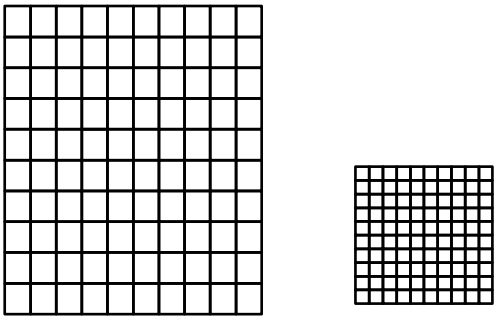

D) 71.42%

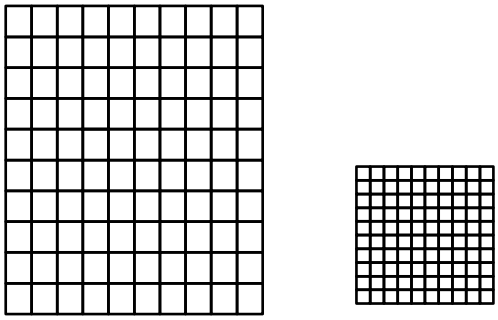

E) 0.38%

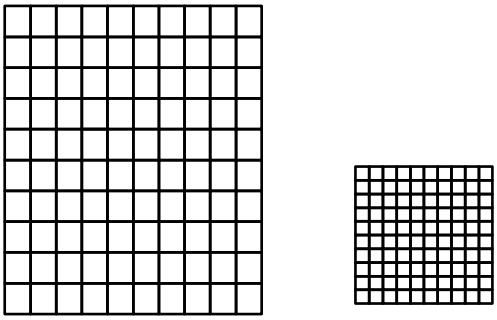

F) 0.64%

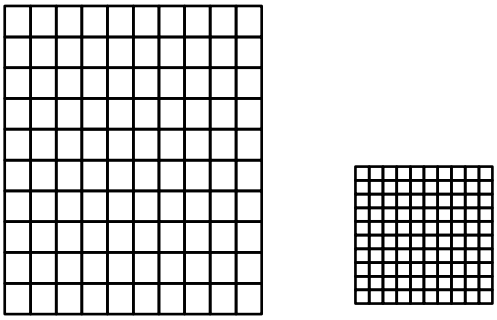